Identifying Improper Fraction Location on a Number Line

Name:

Mark each location described.

1)

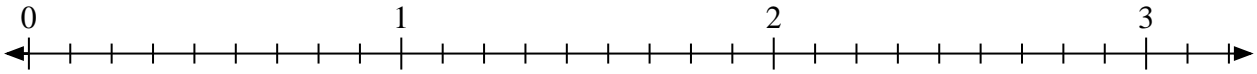

Mark the location of $^{14}/_{9}$

2)

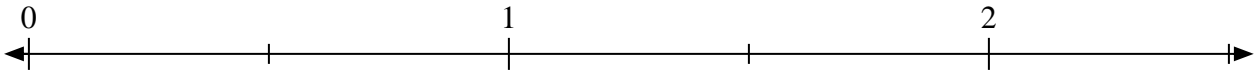

Mark the location of $^{4}/_{2}$

3)

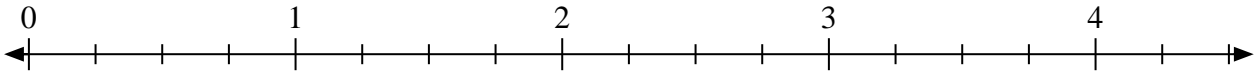

Mark the location of $^{8}/_{4}$

4)

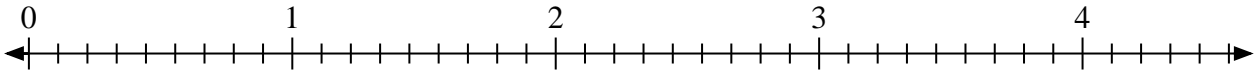

Mark the location of $^{27}/_{9}$

5)

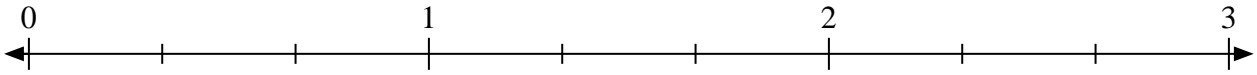

Mark the location of $^{6}/_{3}$

6)

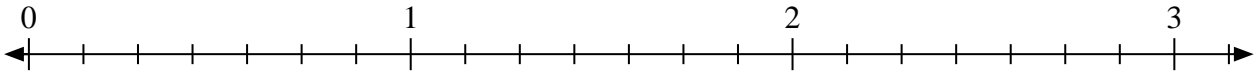

Mark the location of $^{18}/_{7}$

7)

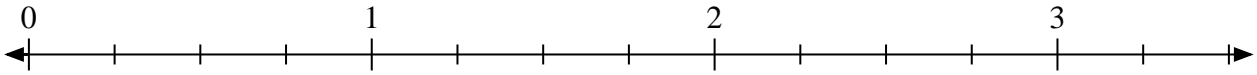

Mark the location of $^{9}/_{4}$

8)

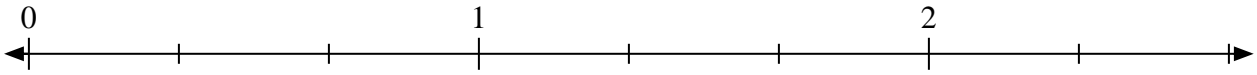

Mark the location of $^{4}/_{3}$

9)

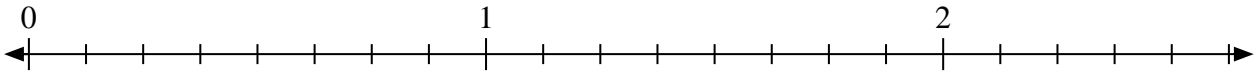

Mark the location of $^{11}/_{8}$

10)

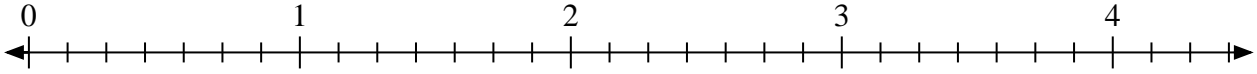

Mark the location of $^{11}/_{7}$

Identifying Improper Fraction Location on a Number Line

Name: **Answer Key**

Mark each location described.

1)

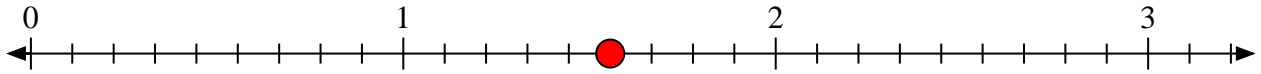

Mark the location of $^{14}/_{9}$

2)

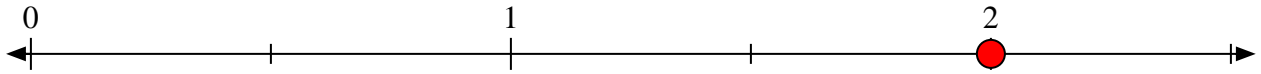

Mark the location of $^{4}/_{2}$

3)

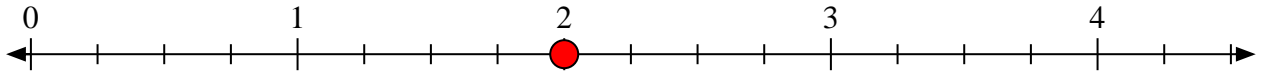

Mark the location of $^{8}/_{4}$

4)

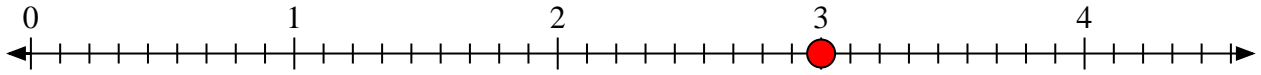

Mark the location of $^{27}/_{9}$

5)

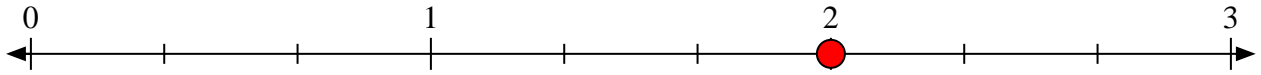

Mark the location of $^{6}/_{3}$

6)

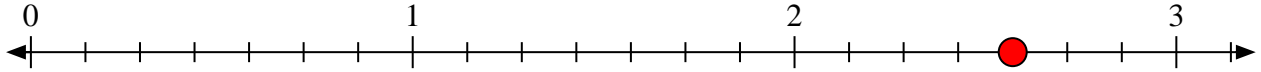

Mark the location of $^{18}/_{7}$

7)

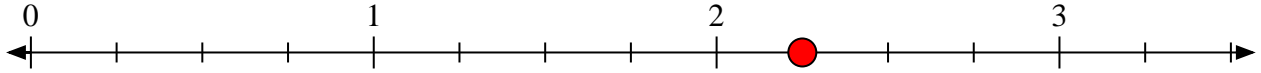

Mark the location of $^{9}/_{4}$

8)

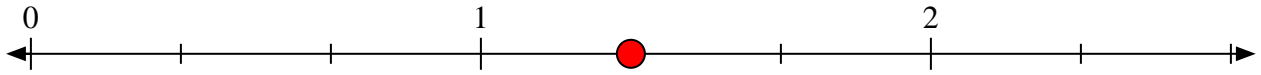

Mark the location of $^{4}/_{3}$

9)

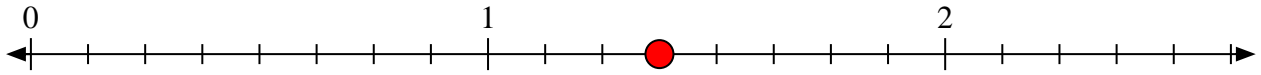

Mark the location of $^{11}/_{8}$

10)

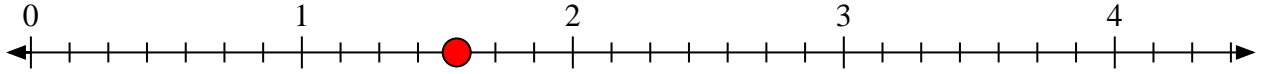

Mark the location of $^{11}/_{7}$

1-10	90	80	70	60	50	40	30	20	10	0